「鏡時計①」

鏡に映った時計が、何時何分か書いてください！

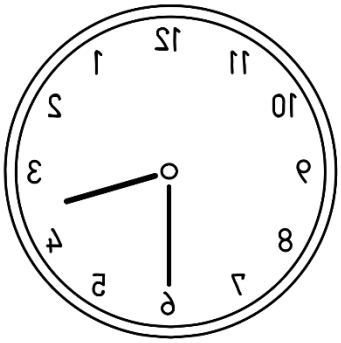

時　　分

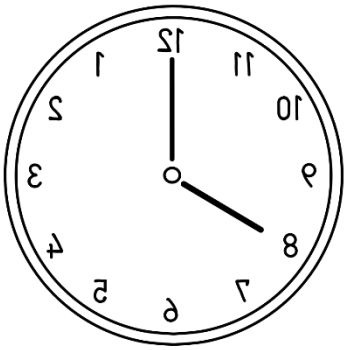

時　　分

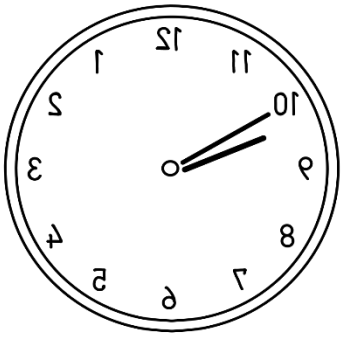

時　　分

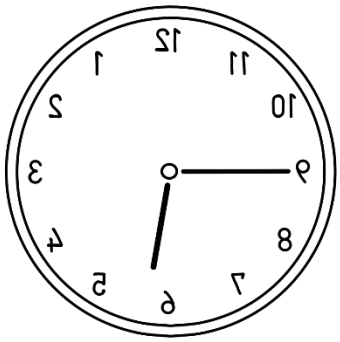

時　　分

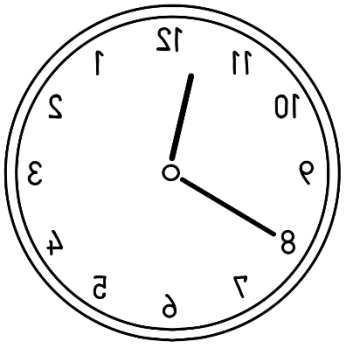

時　　分

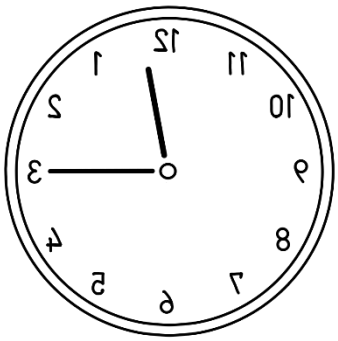

時　　分

塗り絵日和
～ぬりえびより～

「鏡時計①」

鏡に映った時計が、何時何分か書いてください！

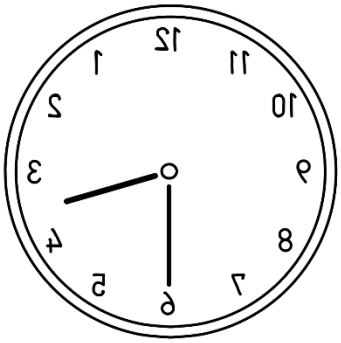

3時 30 分

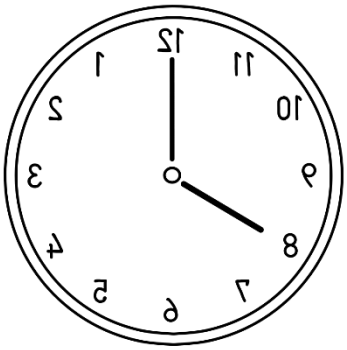

8時　0分

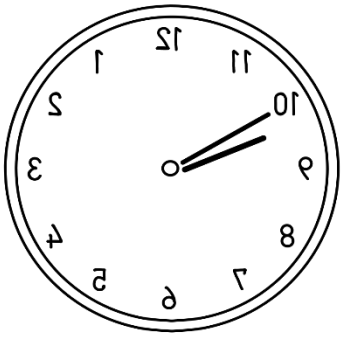

9時 50 分

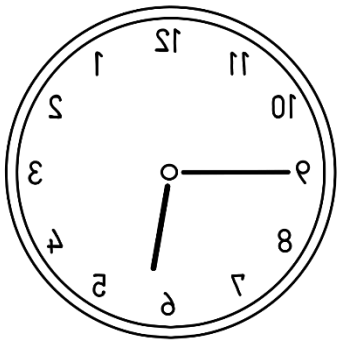

5時 45 分

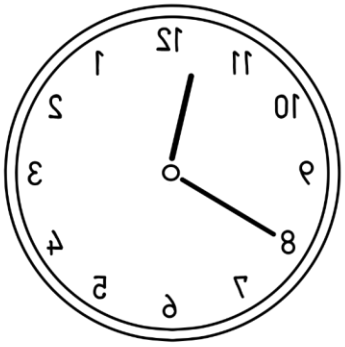

11 時 40 分

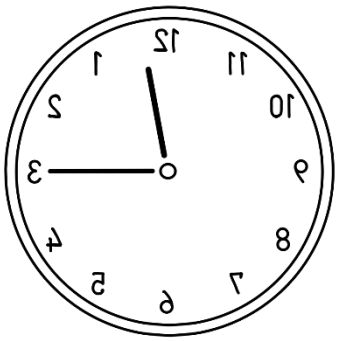

12 時 15 分

塗り絵日和
～ぬりえびより～